Pack of Venns

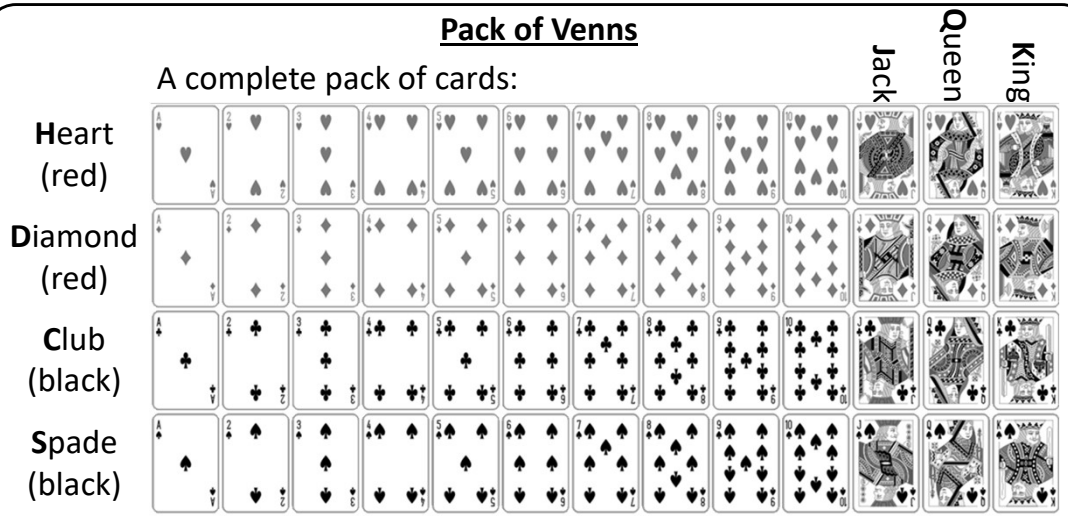

A complete pack of cards:

ξ = A full pack of 52 cards.

Complete each Venn diagram with totals.

a) King Black

b) Red Value of 9

c) Spade Jack

d) Queen Heart

e) Black Number

f) Club Face Card

g) Even Red

h) Diamond Odd

i) Lower than 5 Spade

j) Prime Black

Pack of Venns

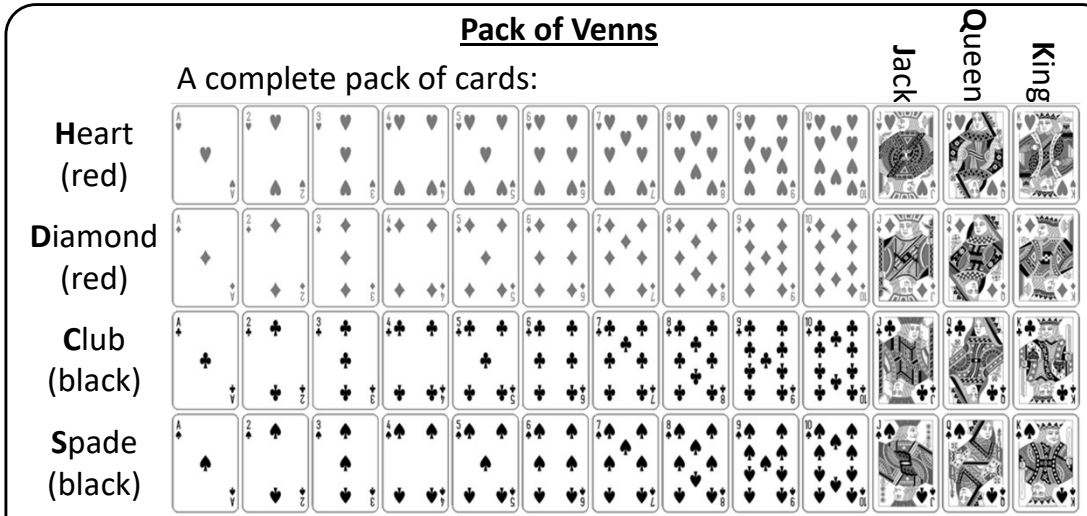

A complete pack of cards:

ξ = A full pack of 52 cards.

Complete each Venn diagram with totals.

a) King Black

b) Red Value of 9

c) Spade Jack

d) Queen Heart

e) Black Number

f) Club Face Card

g) Even Red

h) Diamond Odd

i) Lower than 5 Spade

j) Prime Black

Pack of Venns

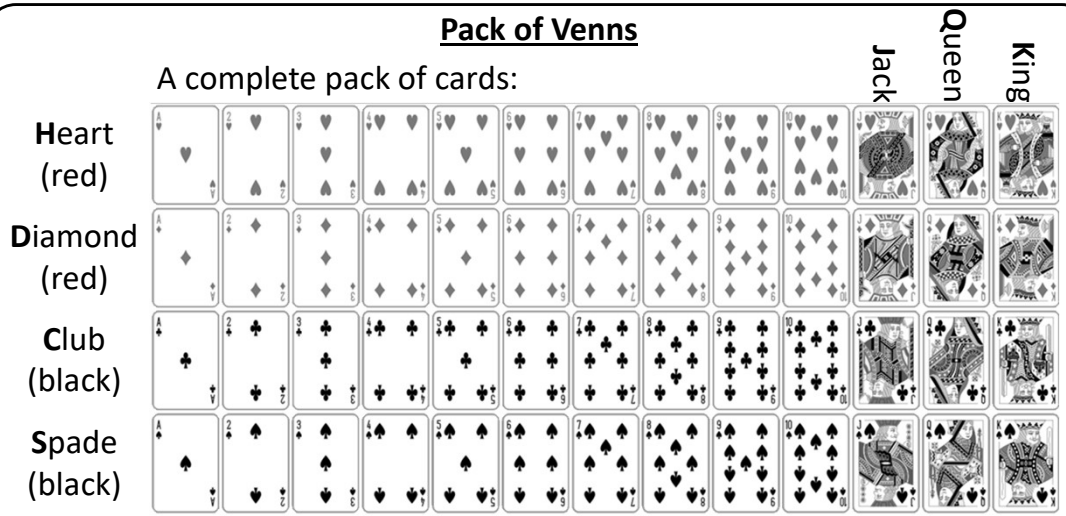

A complete pack of cards:

ξ = A full pack of 52 cards.

Complete each Venn diagram with totals.

a)
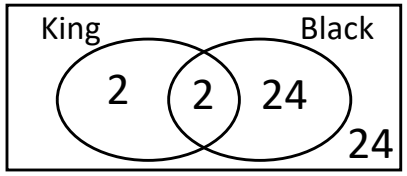

b)
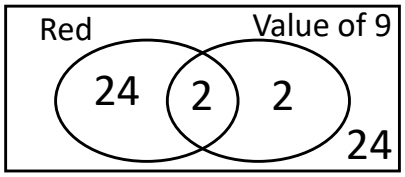

c)
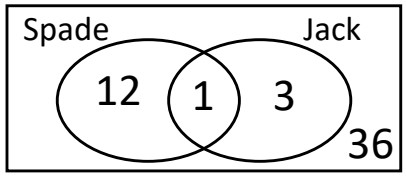

d)
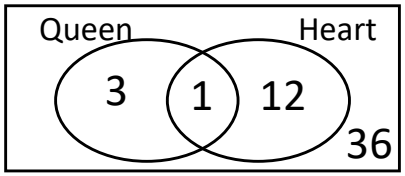

e)
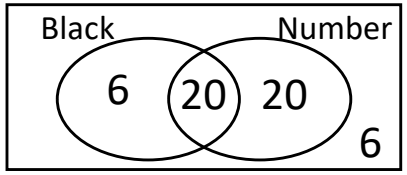

f)
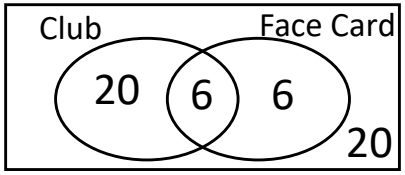

g)
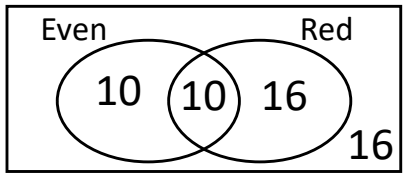

h)
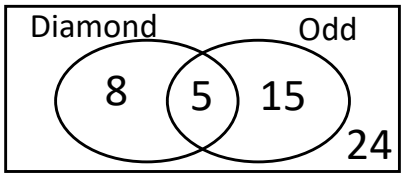

i)
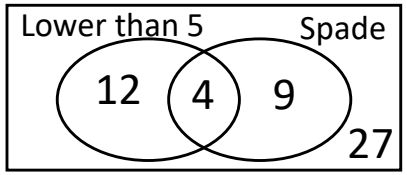

j)
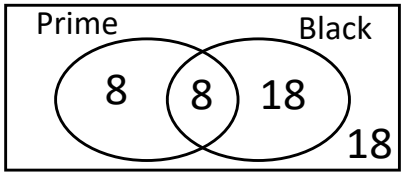

Answers

goteachmaths.co.uk
©